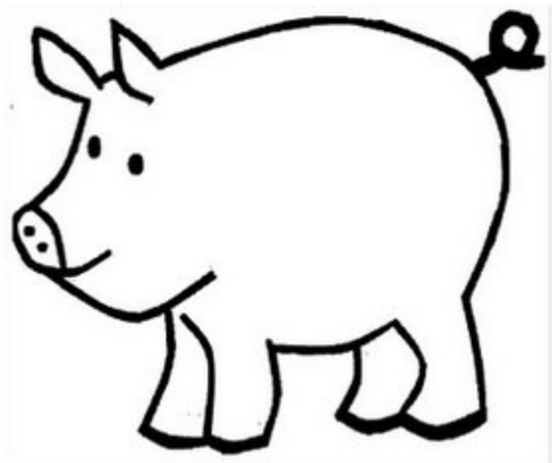

A pig has 4 legs.

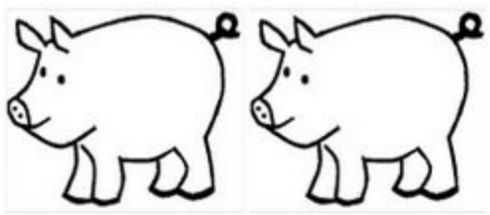

How many legs do 2 pigs have?

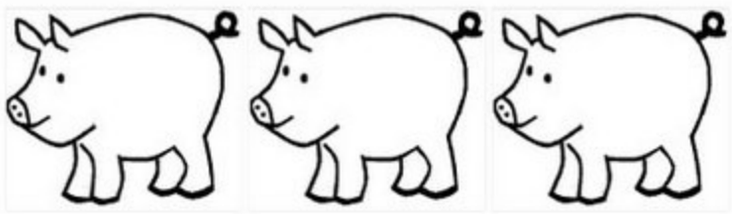

How many legs do 3 pigs have?

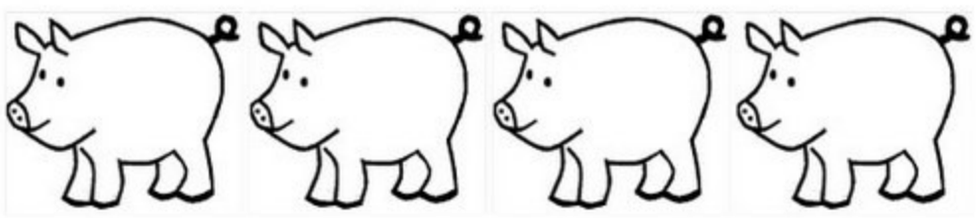

How many legs do 4 pigs have?

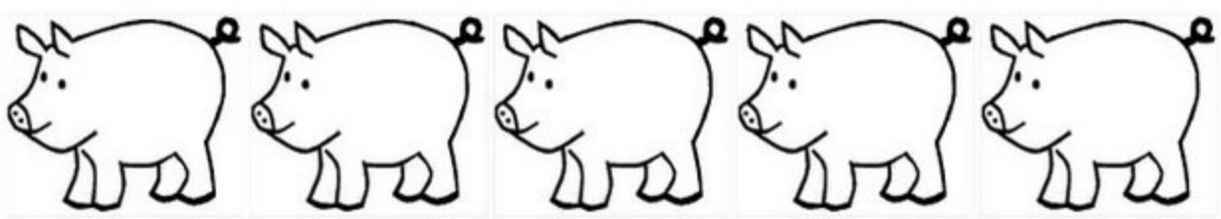

How many legs do 5 pigs have?

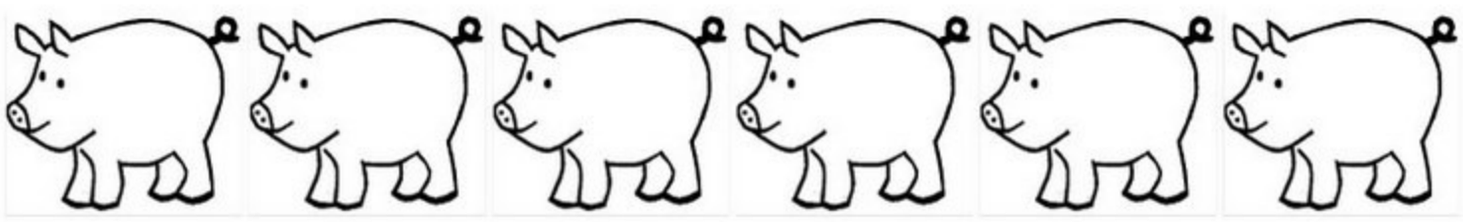

How many legs do 6 pigs have?