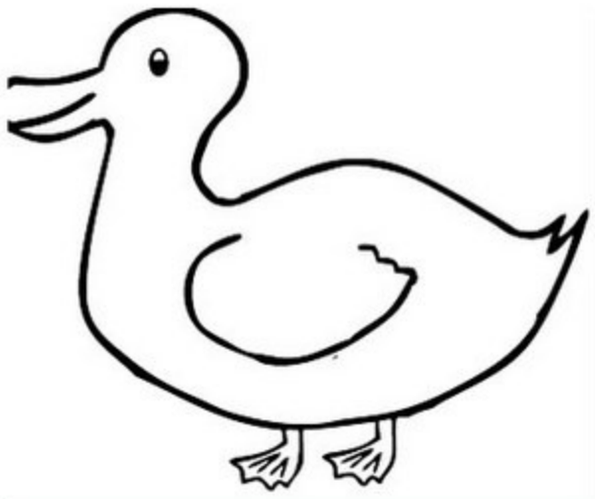

A duck has 2 legs.

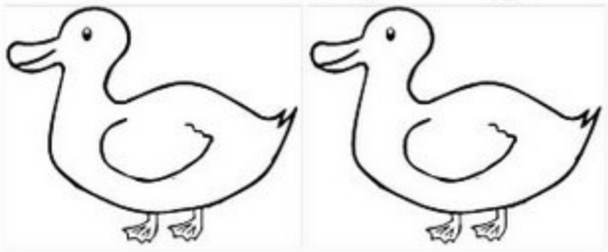

How many legs do 2 ducks have?

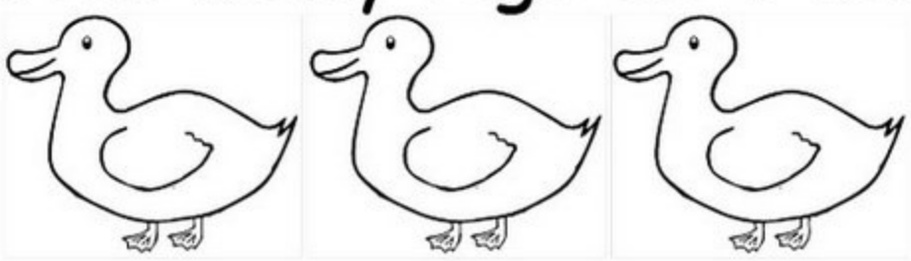

How many legs do 3 ducks have?

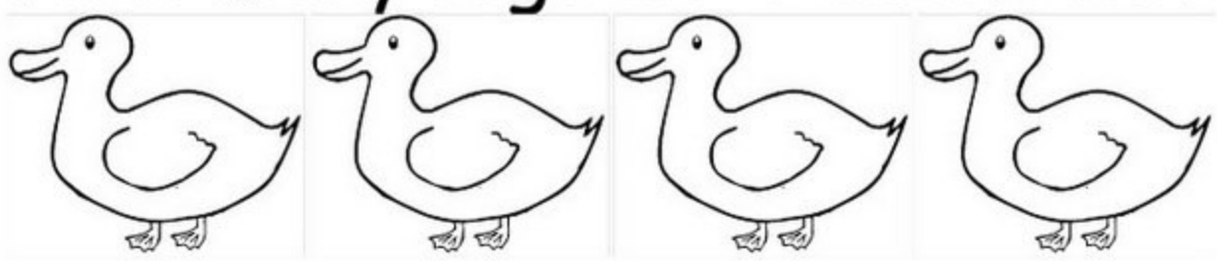

How many legs do 4 ducks have?

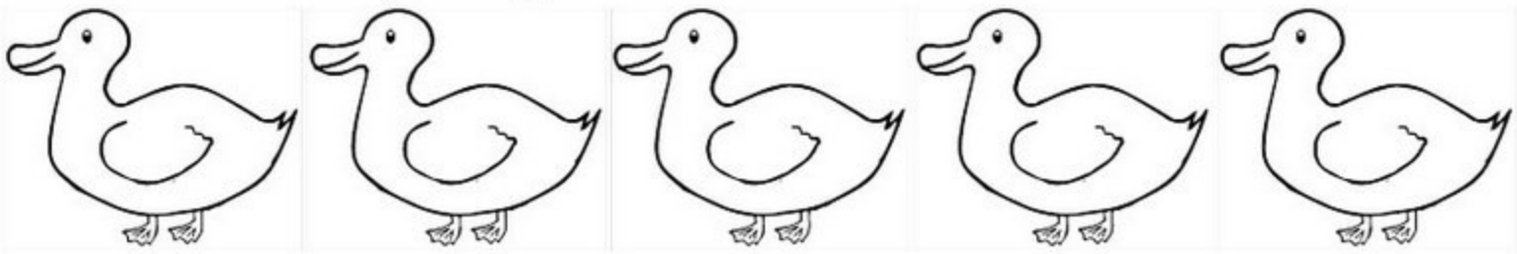

How many legs do 5 ducks have?

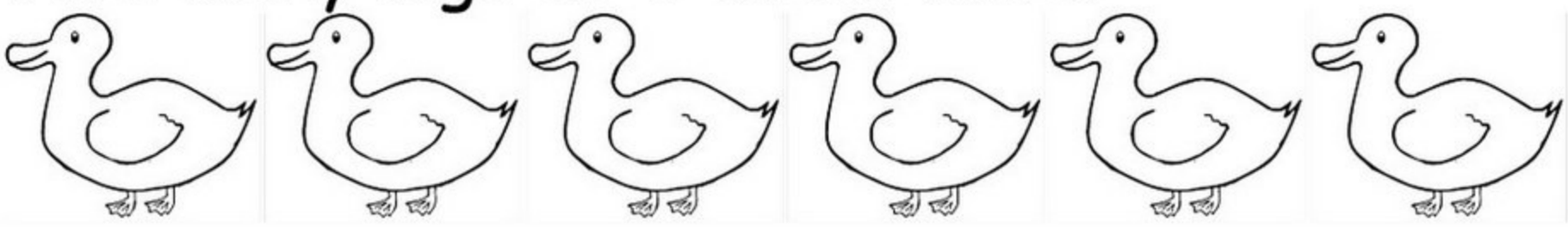

How many legs do 6 ducks have?